Đếm các số từ 1 đến 20

Tên: _____ Ngày tháng: _____ Điểm: ____

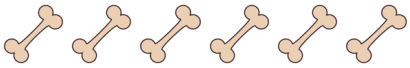	=	
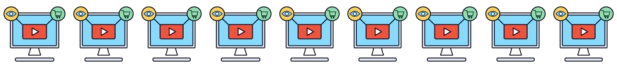	=	
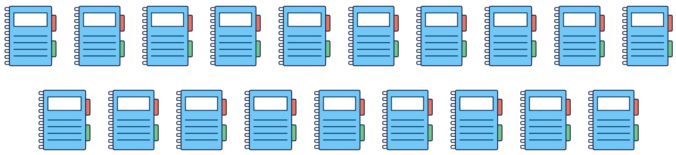	=	
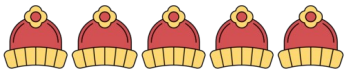	=	
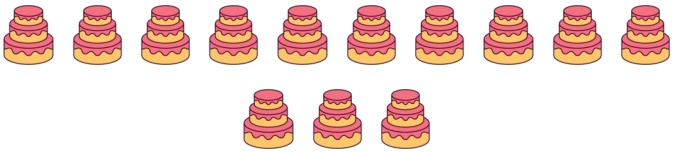	=	
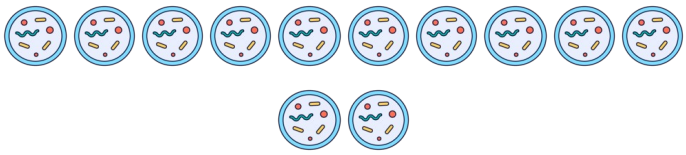	=	
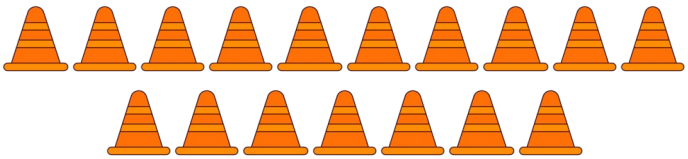	=	
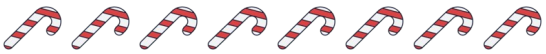	=	
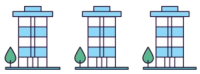	=	
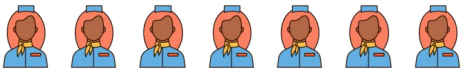	=	

Đếm các số từ 1 đến 20

Tên: _____ Ngày tháng: _____ Điểm: ____

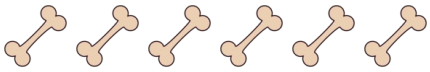	=	6
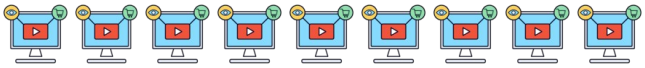	=	9
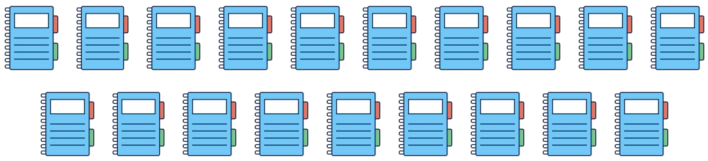	=	19
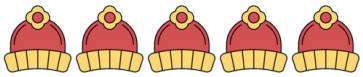	=	5
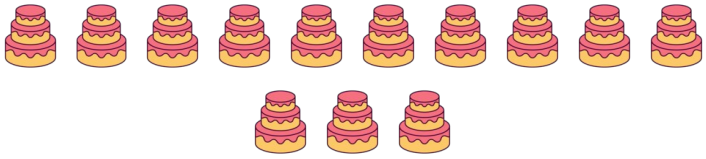	=	13
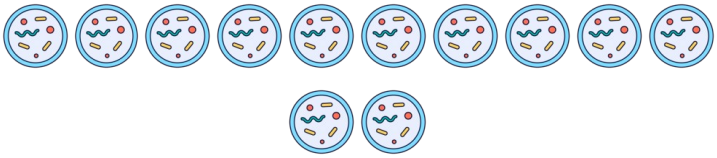	=	12
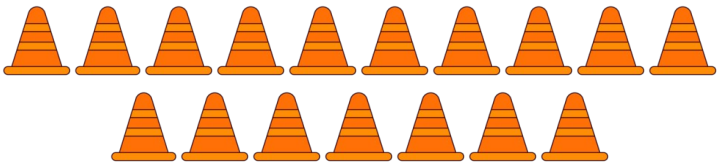	=	17
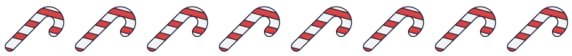	=	8
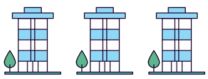	=	3
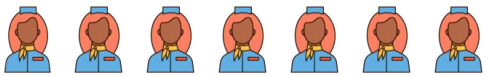	=	7