Đếm các số từ 1 đến 20

Tên: _____ Ngày tháng: _____ Điểm: ____

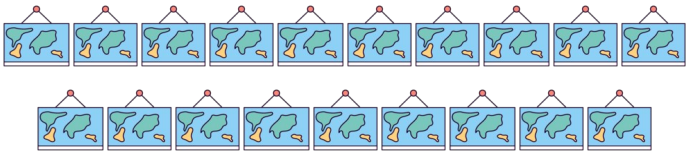	=	
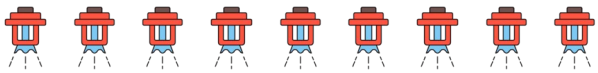	=	
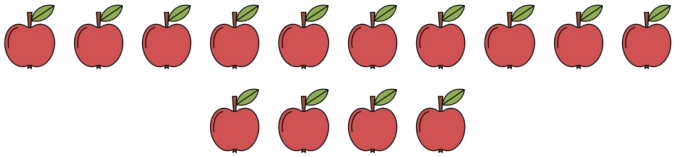	=	
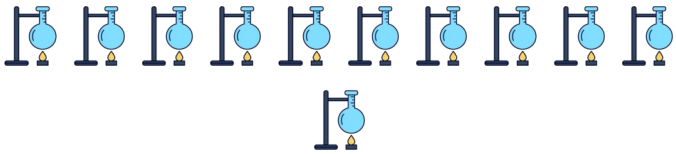	=	
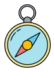	=	
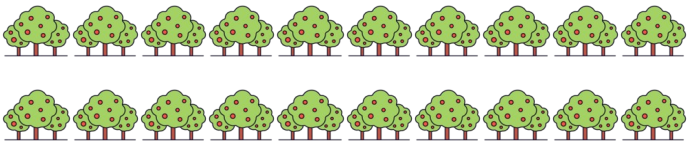	=	
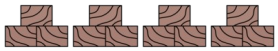	=	
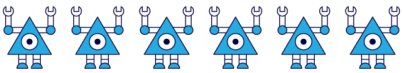	=	
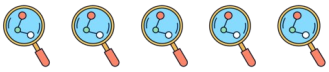	=	
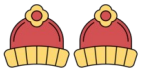	=	

Đếm các số từ 1 đến 20

Tên: _____ Ngày tháng: _____ Điểm: ____

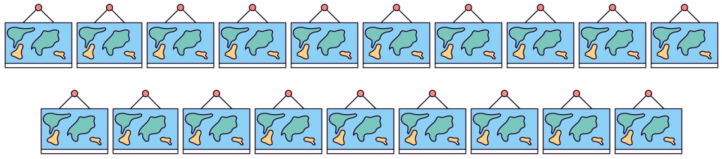	=	19
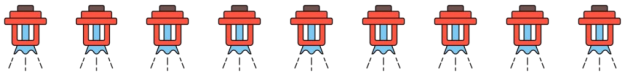	=	9
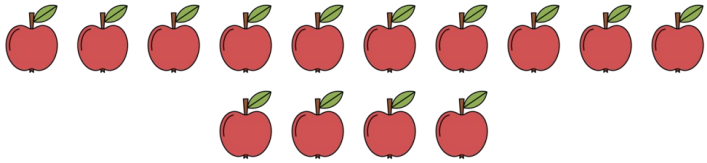	=	14
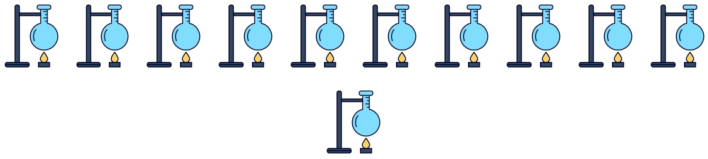	=	11
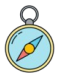	=	1
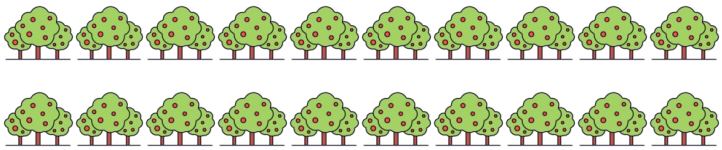	=	20
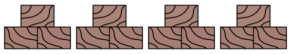	=	4
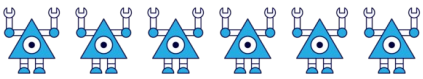	=	6
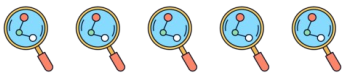	=	5
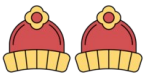	=	2