10までの足し算(絵)

名前: _____ 日にち: _____ スコア: _____

4	+	6	=	
3	+	7	=	
4	+	2	=	
2	+	2	=	
1	+	3	=	
2	+	5	=	
5	+	2	=	
5	+	4	=	
4	+	3	=	
5	+	5	=	

10までの足し算(絵)

名前: _____ 日にち: _____ スコア: _____

4	+	6	=	10
3	+	7	=	10
4	+	2	=	6
2	+	2	=	4
1	+	3	=	4
2	+	5	=	7
5	+	2	=	7
5	+	4	=	9
4	+	3	=	7
5	+	5	=	10