Lisäys enintään 10(kuvia)

Nimi: _____ Päivämäärä: _____ Pisteet: _____

1	+	8	=	
4	+	4	=	
3	+	5	=	
1	+	6	=	
2	+	8	=	
1	+	1	=	
5	+	2	=	
2	+	1	=	
1	+	9	=	
4	+	3	=	

Lisäys enintään 10(kuvia)

Nimi: _____ Päivämäärä: _____ Pisteet: _____

1	+	8	=	9
4	+	4	=	8
3	+	5	=	8
1	+	6	=	7
2	+	8	=	10
1	+	1	=	2
5	+	2	=	7
2	+	1	=	3
1	+	9	=	10
4	+	3	=	7