Lisäys enintään 10(kuvia)

Nimi: _____ Päivämäärä: _____ Pisteet: _____

2	+	1	=	
1	+	8	=	
3	+	1	=	
2	+	5	=	
5	+	3	=	
4	+	4	=	
6	+	4	=	
5	+	2	=	
1	+	1	=	
5	+	5	=	

Lisäys enintään 10(kuvia)

Nimi: _____ Päivämäärä: _____ Pisteet: _____

2	+	1	=	3
1	+	8	=	9
3	+	1	=	4
2	+	5	=	7
5	+	3	=	8
4	+	4	=	8
6	+	4	=	10
5	+	2	=	7
1	+	1	=	2
5	+	5	=	10