# Contar números del 1 al 5

Nombre: _____ Fecha: _____ Puntuación: _____

| | | |
|---|---|---|
| 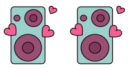 | = | |
| 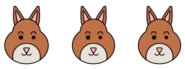 | = | |
| 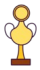 | = | |
| 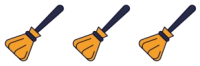 | = | |
| 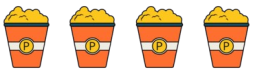 | = | |
| 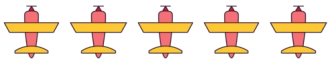 | = | |
| 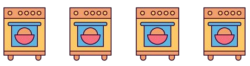 | = | |
| 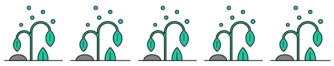 | = | |
| 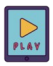 | = | |
| 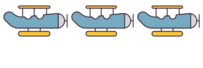 | = | |
| | | |

Contar números del 1 al 5

Nombre: _____ Fecha: _____ Puntuación: _____

| | | |
|---|---|---|
| 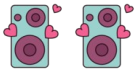 | = | 2 |
| 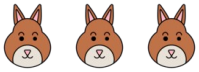 | = | 3 |
| 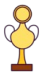 | = | 1 |
| 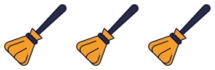 | = | 3 |
| 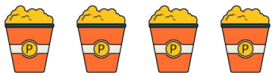 | = | 4 |
| 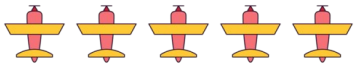 | = | 5 |
| 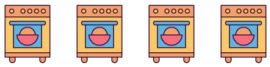 | = | 4 |
| 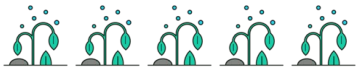 | = | 5 |
| 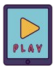 | = | 1 |
| 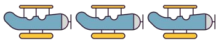 | = | 3 |