Suma hasta 10(fotos)

Nombre: _____ Fecha: _____ Puntuación: _____

3	+	7	=	
4	+	4	=	
6	+	1	=	
2	+	5	=	
1	+	4	=	
1	+	6	=	
3	+	5	=	
3	+	1	=	
6	+	4	=	
3	+	3	=	

Suma hasta 10(fotos)

Nombre: _____ Fecha: _____ Puntuación: _____

3	+	7	=	10
4	+	4	=	8
6	+	1	=	7
2	+	5	=	7
1	+	4	=	5
1	+	6	=	7
3	+	5	=	8
3	+	1	=	4
6	+	4	=	10
3	+	3	=	6