Tælle tal 1 til 20

Navn: _____ Dato: _____ Score: ____

| | | |
|---|---|---|
| 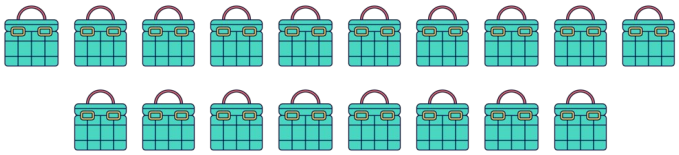 | = | |
| 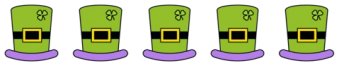 | = | |
| 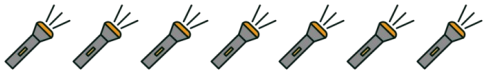 | = | |
| 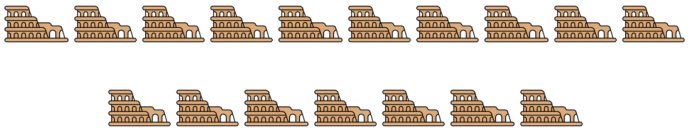 | = | |
| 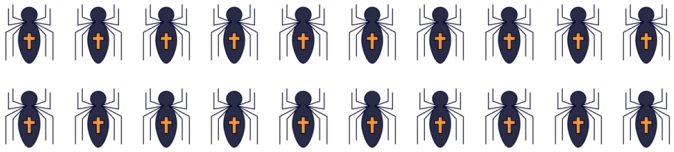 | = | |
| 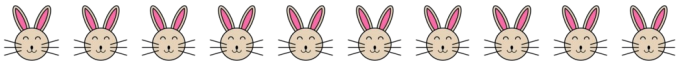 | = | |
| 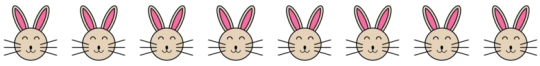 | = | |
| 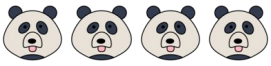 | = | |
| 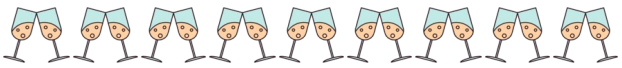 | = | |
| 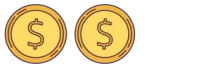 | = | |

Tælle tal 1 til 20

Navn: _____ Dato: _____ Score: ____

| | | |
|---|---|---|
| 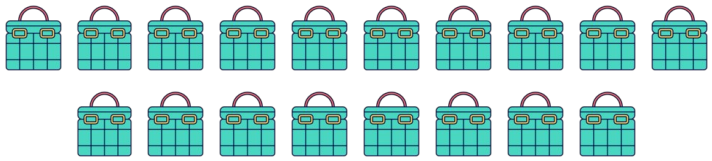 | = | 18 |
| 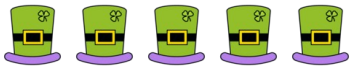 | = | 5 |
| 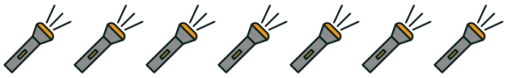 | = | 7 |
| 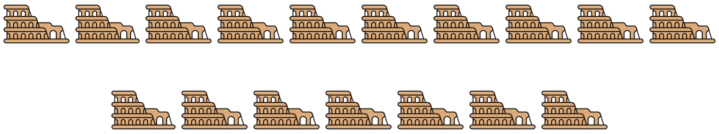 | = | 17 |
| 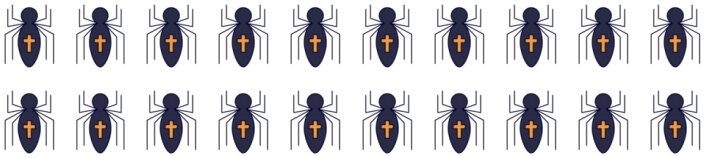 | = | 20 |
| 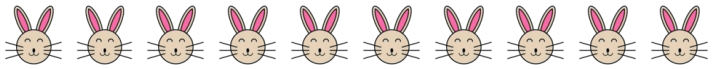 | = | 10 |
| 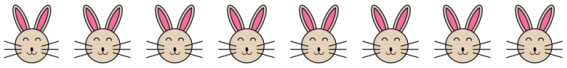 | = | 8 |
| 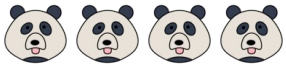 | = | 4 |
| 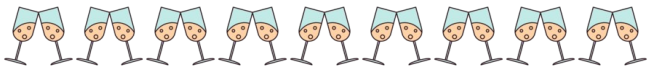 | = | 9 |
| 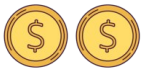 | = | 2 |